



















Napiš do čtverečku, kolik korun mají zvířátka v peněžence:

  <input type="text"/> Kč	  <input type="text"/> Kč	  <input type="text"/> Kč
  <input type="text"/> Kč	  <input type="text"/> Kč	  <input type="text"/> Kč
  <input type="text"/> Kč	  <input type="text"/> Kč	  <input type="text"/> Kč