Rozstříhej kartičky po celé čáře a pak přilož číslice k obrázkům, mezi číslice napiš znaménko nerovnosti.

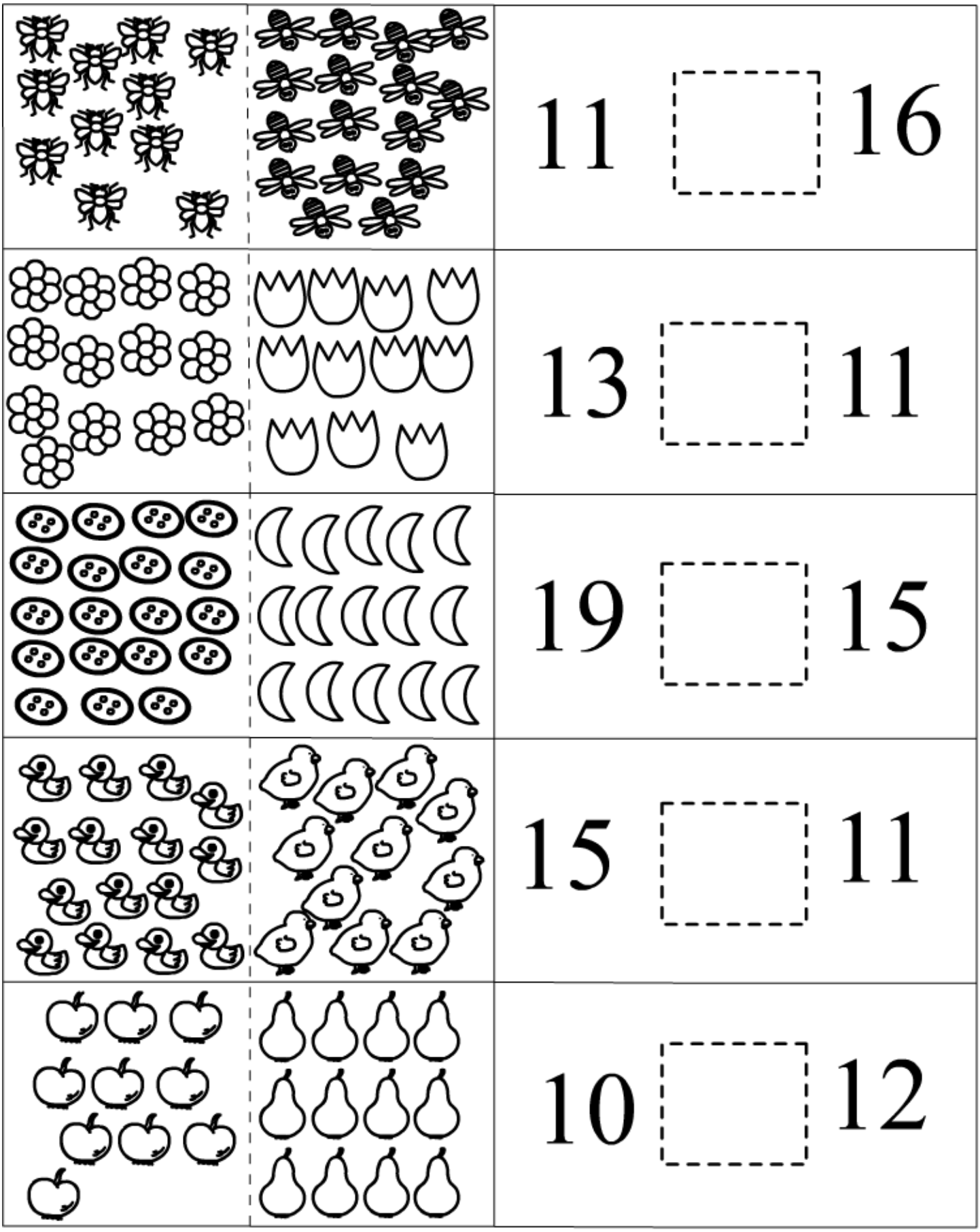